Counting By 5

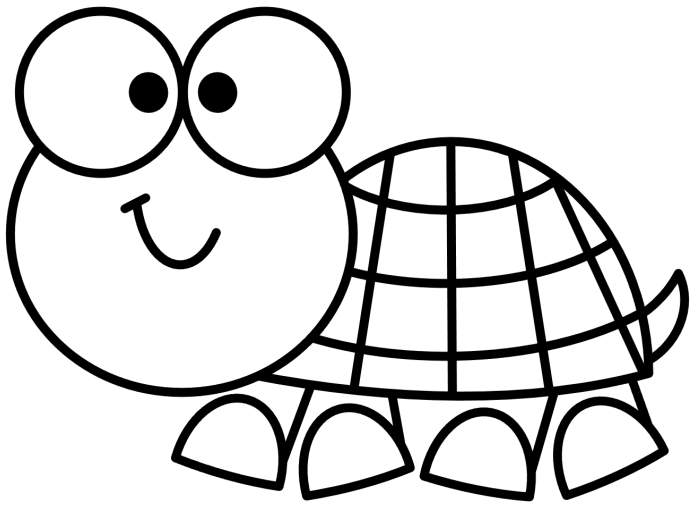

- Counting by 5 up to 50.
- Circle the fish below counting by 5 and write the total fishes.
- Colour the fish.

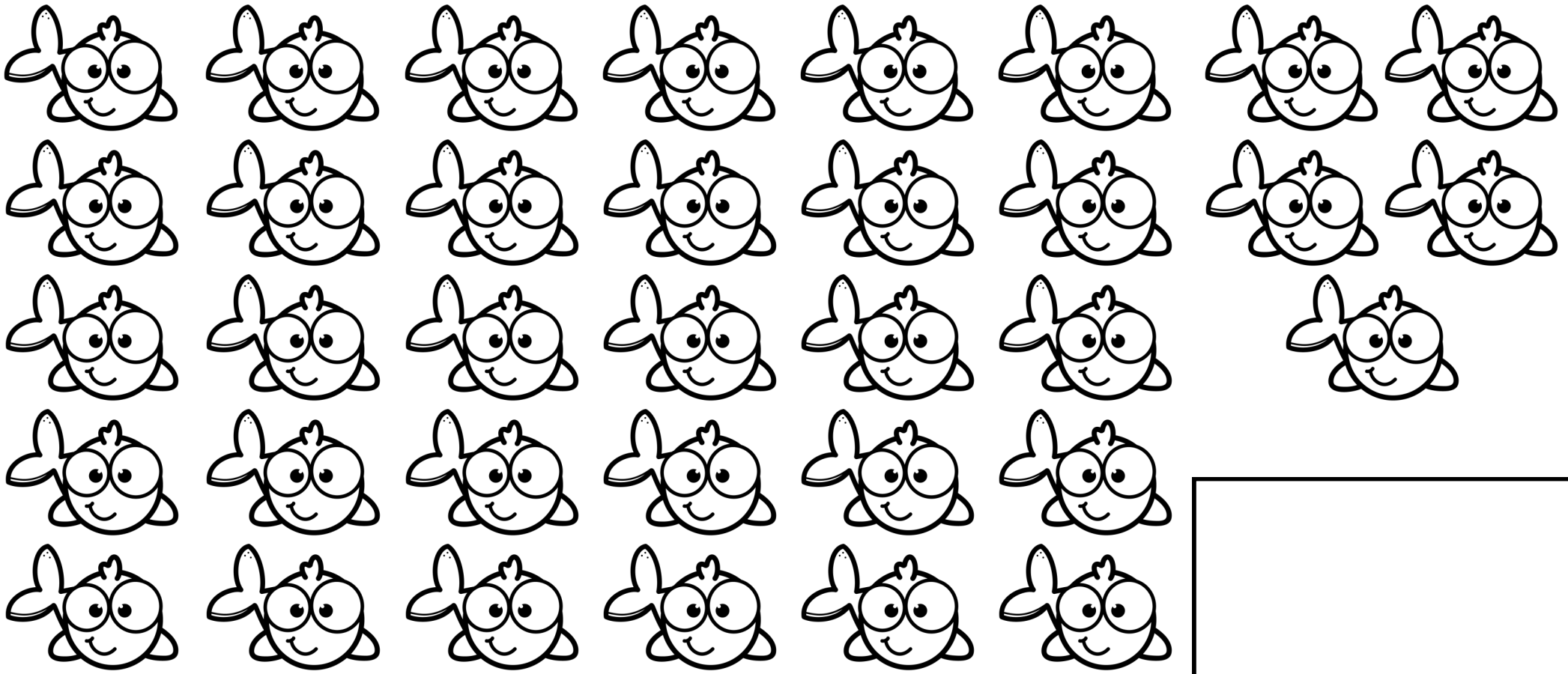

- Circle the fish counting by 5.

Total fishes