Learning About Canadian Penny Booklet

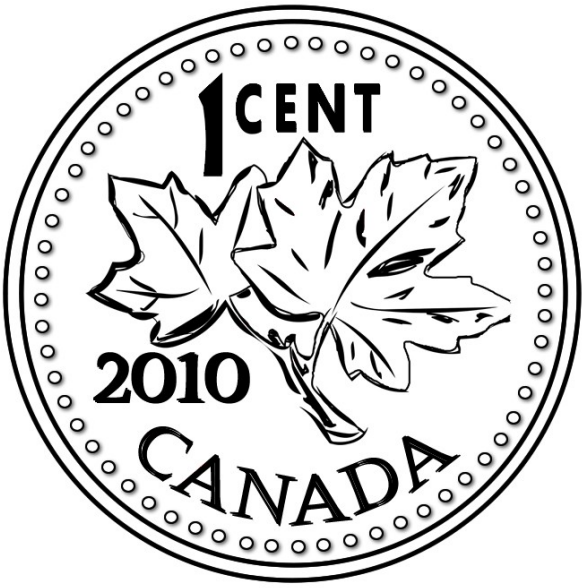

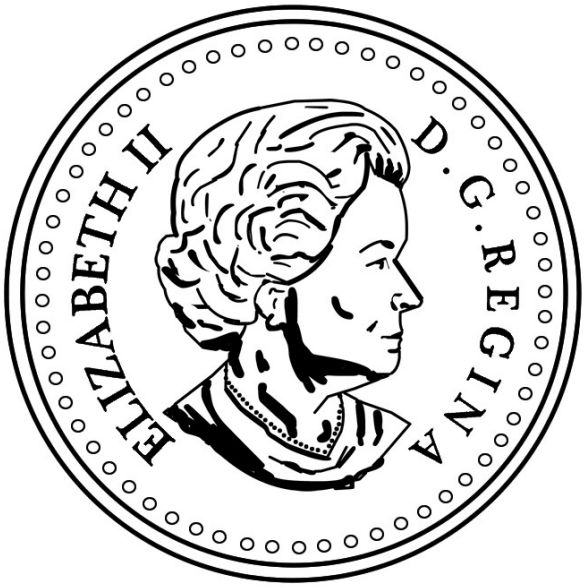

Name: _____

Penny

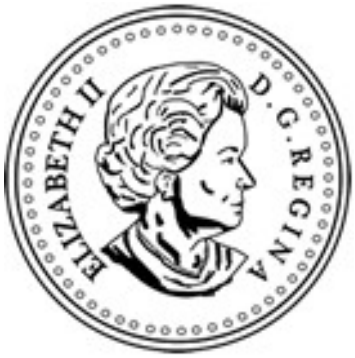

Back

A penny is

_____cent

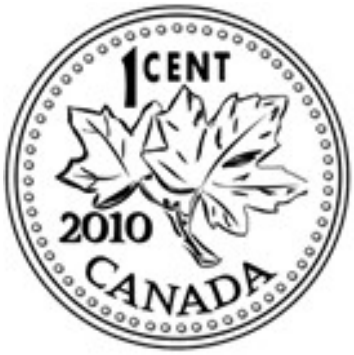

Front

Circle and colour the Pennies Brown:

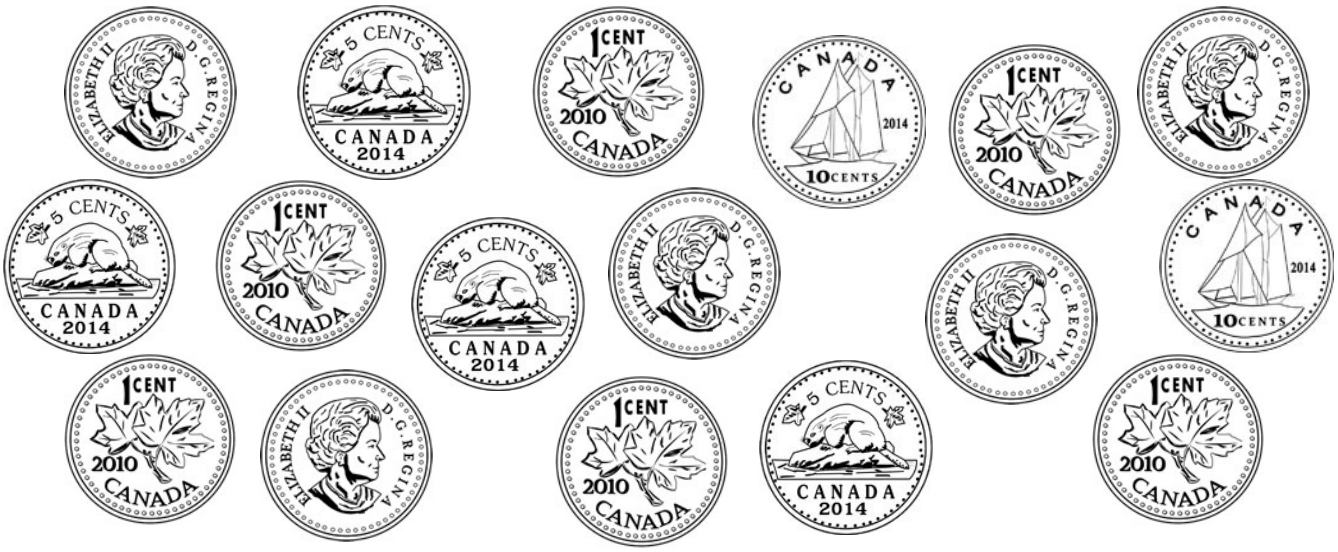

Count the money

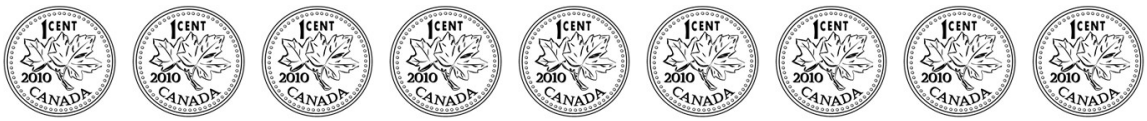

Count the pennies and write the amounts.

_____ _____ _____ _____ _____ _____ _____ _____ _____ _____

Colour in the amount:

4 ¢

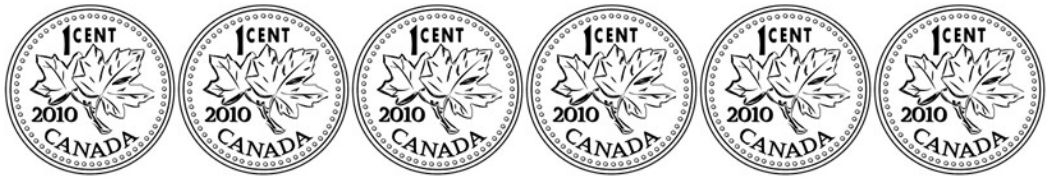

5 ¢

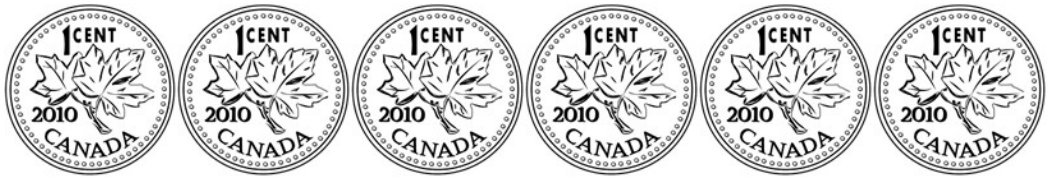

3 ¢

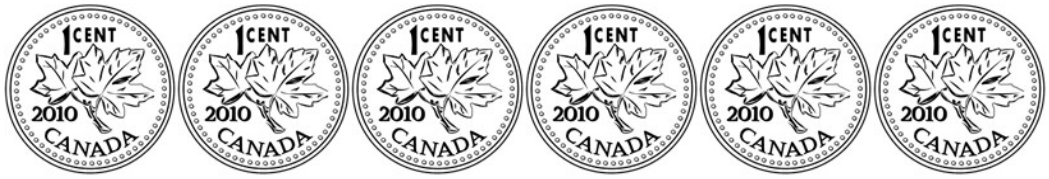

6 ¢

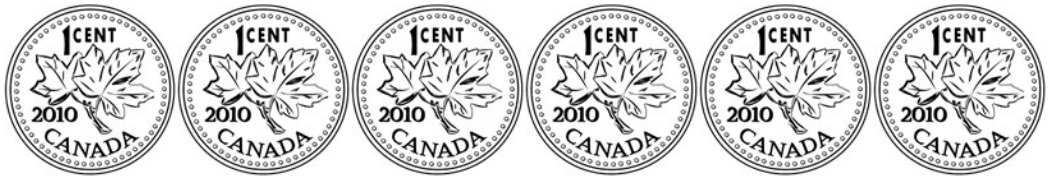

Adding Pennies:

Count the pennies and write the subs below.

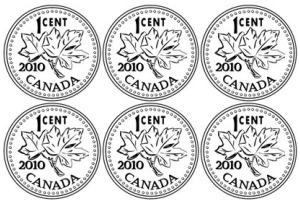

+

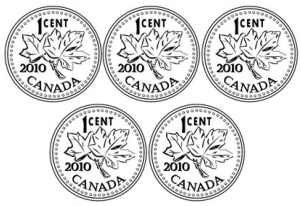

= _____ ¢

___ + ___ = _____

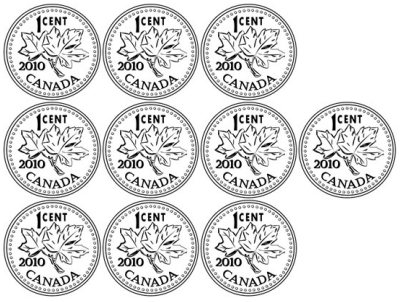

+

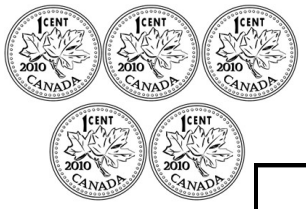

= _____ ¢

___ + ___ = _____

Subtraction Pennies:

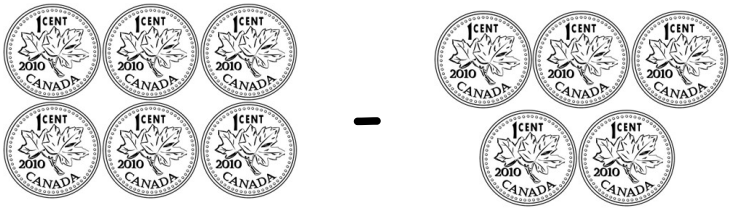

Take away the pennies and write the subs below.

= _____ ¢

___ - ___ = _____

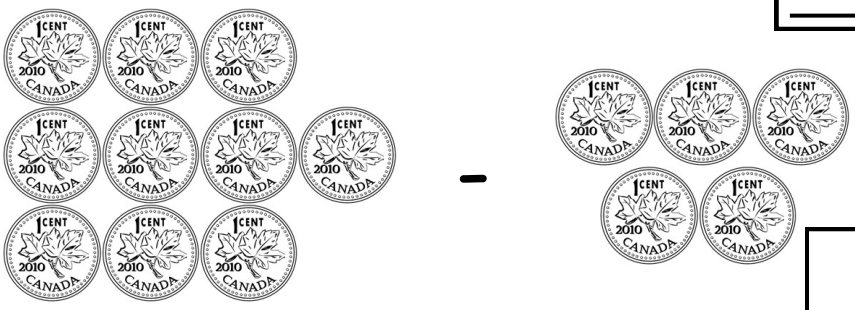

= _____ ¢

___ - ___ = _____

Identify the penny

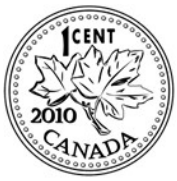

Circle one correct answers.

Quarter

Penny

Nickel

Penny

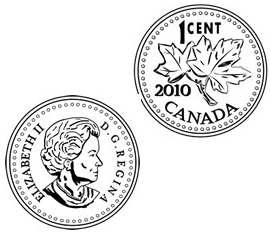

Write and trace the word.

_____

Penny

How Much:

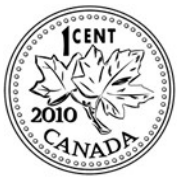

Write how many pennies coin it takes to make a dollar.

_____

= 1 Dollar

Supermarket

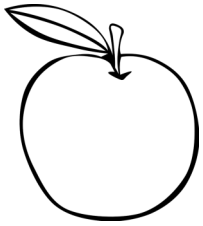

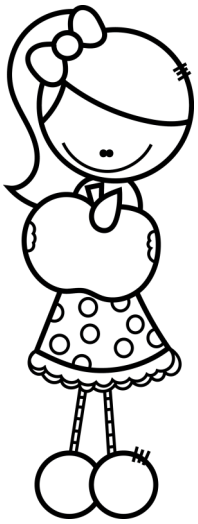

Read the sentence and draw groups of pennies below to Make $ 1.10

Jenny wants to buy 5 apples for $1.10 How many pennies does Jenny need to make $1.10